KD LIVE
STUDY CONTENTS THAT GET YOU SELECTED
5 LAKH+ STUDENTS Already enrolled with our selection focused courses.
30+ EXPERT INSTRUCTORS Our instructors are the best In the industry
10000+ HOURS OF VIDEOS All videos are well-explained for you to get every bit out of the videos
FREE PDF

Trigonometry Questions Overview

Trigonometry Questions have a good weightage in the Ssc Chsl Exam and the type of question asked in Ssc Chsl exam is similar to the question mentioned below. It has been solved and explained by KD Live Experts under the guidance of Neetu Mam and they have tried to elaborate the concept used in Trigonometry Questions.

Question On Trigonometry

Two ships are approaching a lighthouse from the same side. The angle of elevations of the top of the lighthouses from the ships are 30° and 60°. If the ships are 1003 m apart, then what is the height of the lighthouse?

Difficulty : Moderate

Average Time : 37 Seconds

Trigonometry Questions Options

1. 25 m
2. 100 m
3. 150 m
4. 1003 m

Trigonometry Questions Solution

The correct answer is **option 3** i.e. **150 m**

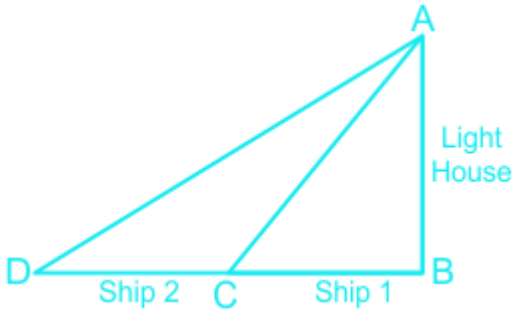

In triangle ABC,

tan ACB = AB/BC

Follow us on
Address : 1997, Mukherjee Nagar, 110009
Email : online@kdcampus.org
Call : +91 95551 08888
Download the App
GET IT ON Google Play

tan 60° = AB/BC

BC = AB/3

In triangle ABD,

tan ADB = AB/BD

tan 30° = AB/BD

BD = AB3

CD = BD – BC

1003 = AB (3 – 1/3)

1003 = AB (3 – 1) /3

300 = 2 AB

AB = 150 m

Trigonometry Questions Tips and Tricks

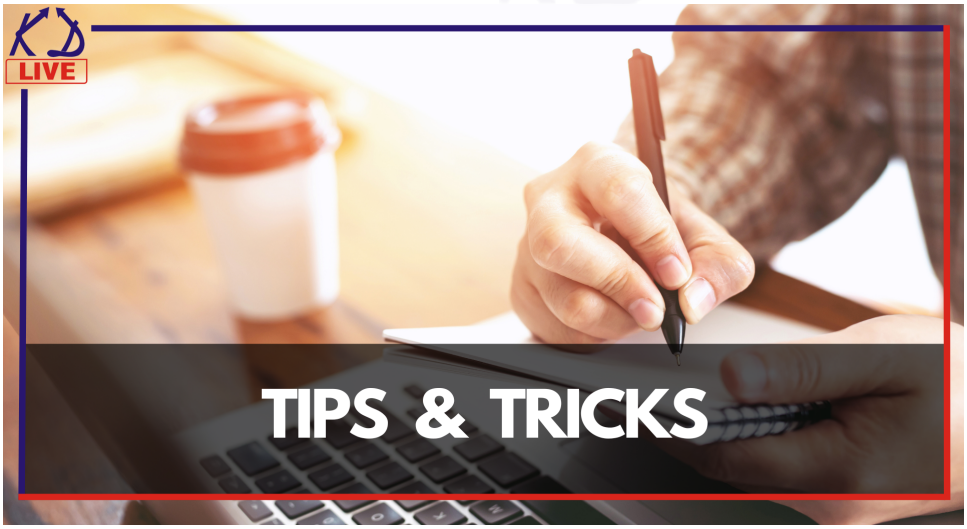

1. Try to solve Trigonometry Questions without taking any help from the solutions.
2. Trigonometry Questions require proper usage of concept so firstly read the question thoroughly and then use the right concept.
3. In case you're not able to solve the question in less than 30 seconds in the exam then you should skip the question and move to the next question.

Follow us on
Address : 1997, Mukherjee Nagar, 110009
Email : online@kdcampus.org
Call : +91 95551 08888
Download the App
GET IT ON Google Play

Daily Current Affairs

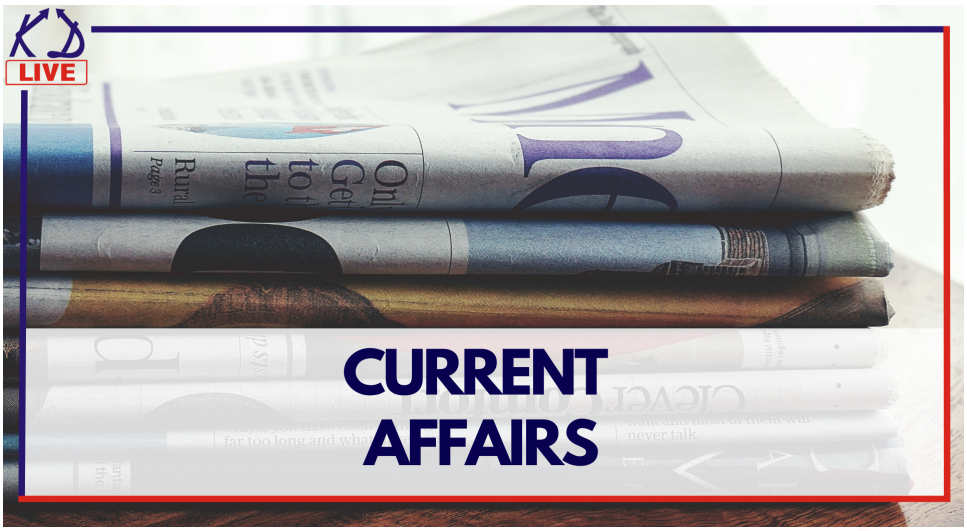

KD Live is providing Current Affairs on a daily basis for SSC and a current affairs quiz too for the practice. For the Current Affairs please Click Here and for the current affairs quiz please Click Here.

KD Live Free Offerings

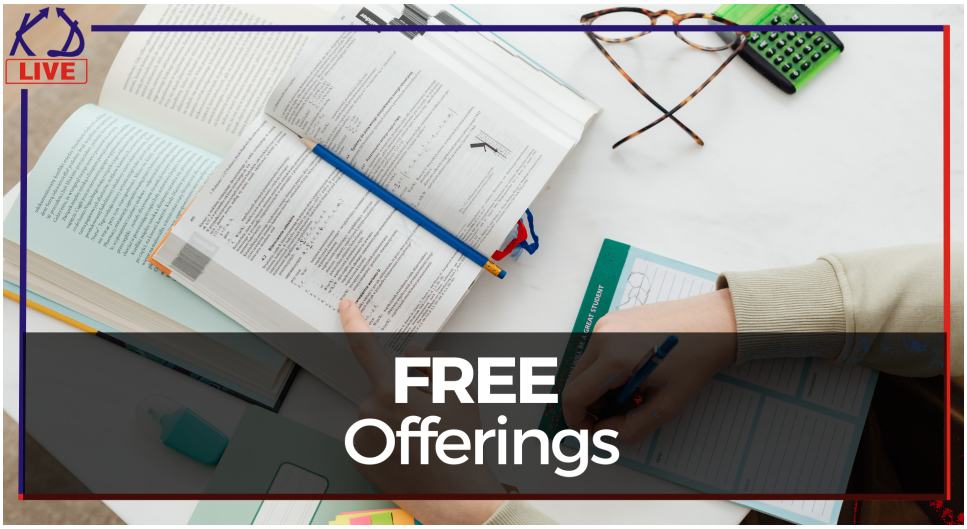

KD Live is Offering Every Information and Study Material required for the self study. Please click on the following links for accessing those.

Study Plan
General Science
General Awareness

Follow us on
Address : 1997, Mukherjee Nagar, 110009
Email : online@kdcampus.org
Call : +91 95551 08888
Download the App
GET IT ON Google Play

KD LIVE
STUDY CONTENTS THAT GET YOU SELECTED
5 LAKH+ STUDENTS Already enrolled with our selection focused courses.
30+ EXPERT INSTRUCTORS Our instructors are the best In the industry
10000+ HOURS OF VIDEOS All videos are well-explained for you to get every bit out of the videos
FREE PDF

General Knowledge
Quantitative Aptitude
Logical Reasoning
English Language
Today In History
Previous Year Question
Syllabus
Know Your State
Know Your Country
Know Your City
Know Your Leader
Books And Authors
Daily Vocabulary
Daily Editorial
Latest Notifications
Exam Dates
Admit Card
Exam Results
Exam Cutoff
Exam Eligibility
Exam Pattern
Answer Key
Important Days

Further Guidance on Trigonometry Questions

For Asking any query on Trigonometry Questions please mail Send Email or you can fill the form at KD Live.

About KD Live

KD live has an expertise in providing apt explanations for the Trigonometry Questions since 2008. More than 10 lakh aspirants have cleared competitive exams under the guidance of Neetu Mam. Study.kdcampus.live is providing free information on various topics and for the Ssc Chsl Exam you can refer the following link Click Here however if you want to practice more questions then please refer the following link Click Here.

About Neetu Mam

Neetu Mam is primarily passionate for the English language and teaching from the last 20 years however for the Trigonometry Questions. She has guided her team to provide the best explanation for the question.

Follow us on
Address : 1997, Mukherjee Nagar, 110009
Email : online@kdcampus.org
Call : +91 95551 08888
Download the App
GET IT ON Google Play