KD LIVE
STUDY CONTENTS THAT GET YOU SELECTED
5 LAKH+ STUDENTS Already enrolled with our selection focused courses.
30+ EXPERT INSTRUCTORS Our instructors are the best In the industry
10000+ HOURS OF VIDEOS All videos are well-explained for you to get every bit out of the videos
FREE PDF

Distance And Direction Questions Overview

Distance And Direction Questions have a good weightage in the Ssc Chsl Exam and the type of question asked in Ssc Chsl exam is similar to the question mentioned below. It has been solved and explained by KD Live Experts under the guidance of Neetu Mam and they have tried to elaborate the concept used in Distance And Direction Questions.

Comprehension On Distance And Direction Questions

Direction: Study the following data carefully and answer the questions accordingly. There are two concentric square fields. X and Y are running on these fields. X runs on the outer field and Y runs on the inner field. X starts running from point P and after a distance of 40m, he reaches point R. From here, he took a left turn and reaches point S after a distance of 30m. Now, he took a left turn and run 40m to reach point Q, which is 30m east of point P. Y starts running a distance of 20m in the north to reach point K from point L. Now, he took two consecutive left turns to reach point M after running 15m and 20m respectively. The shortest distance between the points J and L is 25m. Point J is 20m north of point M.

Question On Distance And Direction

The endpoint of Y is in which direction of the endpoint of X?

Difficulty : Moderate

Average Time : 71 Seconds

Distance And Direction Questions Options

1. West
2. South
3. North-East
4. South-West
5. None of these

Distance And Direction Questions Solution

The correct answer is option 4 i.e. 'South-West'.

Follow us on
Address : 1997, Mukherjee Nagar, 110009
Email : online@kdcampus.org
Call : +91 95551 08888
Download the App
GET IT ON Google Play

Understanding	Application
X starts running from point P and after a distance of 40m, he reaches point R. From here, he took a left turn and reaches point S after a distance of 30m. Now, he took a left turn and run 40m to reach point Q, which is 30m east of point P. Y starts running a distance of 20m in the north to reach point K from point L. Now, he took two consecutive left turns to reach point M after running 15m and 20m respectively. The shortest distance between the points J and L is 25m. Point J is 20m north of point M.	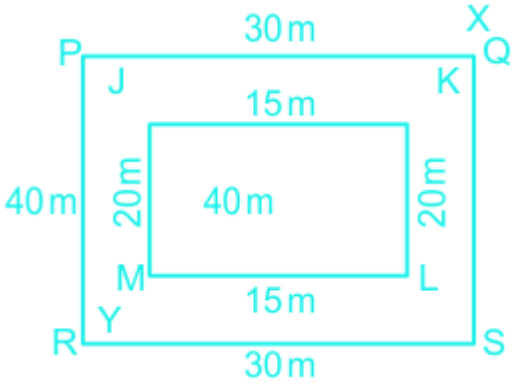

Distance And Direction Questions Tips and Tricks

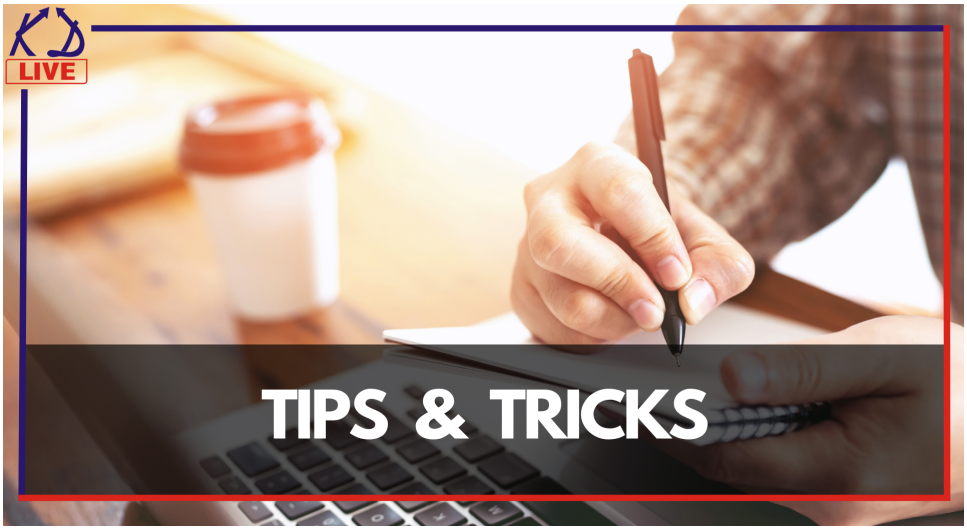

1. Try to solve Distance And Direction Questions without taking any help from the solutions.

Follow us on
Address : 1997, Mukherjee Nagar, 110009
Email : online@kdcampus.org
Call : +91 95551 08888
Download the App
GET IT ON Google Play

Distance And Direction Questions require proper usage of concept so firstly read the question thoroughly and then use the right concept.

3. In case you're not able to solve the question in less than 30 seconds in the exam then you should skip the question and move to the next question.

Daily Current Affairs

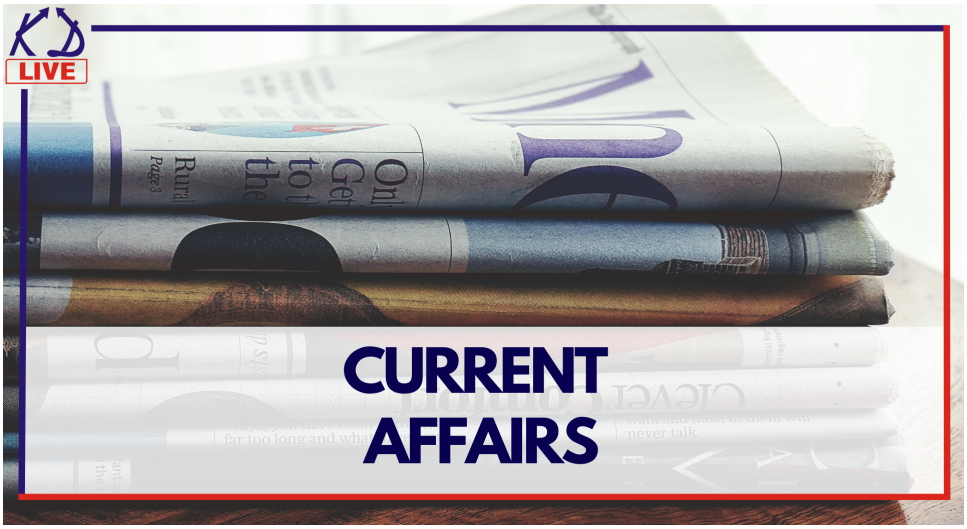

KD Live is providing Current Affairs on a daily basis for SSC and a current affairs quiz too for the practice. For the Current Affairs please Click Here and for the current affairs quiz please Click Here.

KD Live Free Offerings

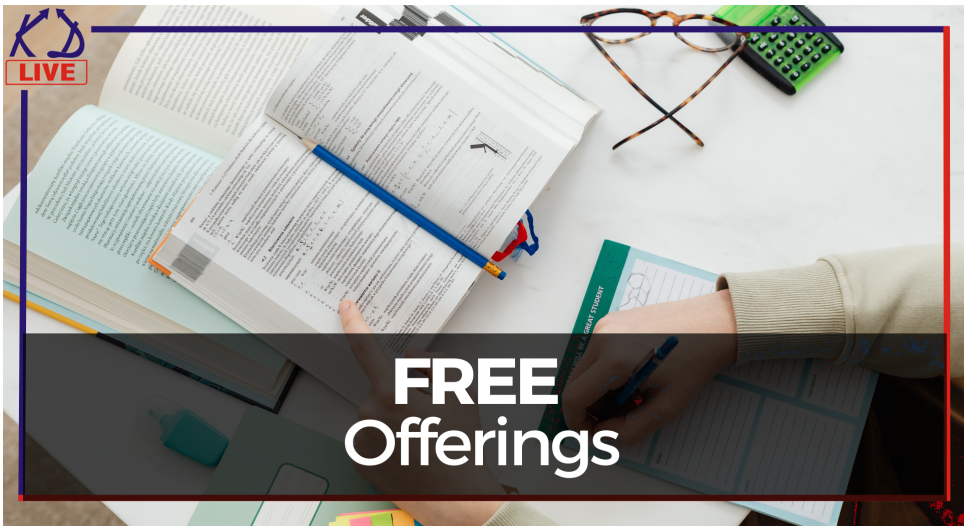

KD Live is Offering Every Information and Study Material required for the self study. Please click on the following links for

Follow us on
Address : 1997, Mukherjee Nagar, 110009
Email : online@kdcampus.org
Call : +91 95551 08888
Download the App
GET IT ON Google Play

accessing those.

Study Plan
General Science
General Awareness
General Knowledge
Quantitative Aptitude
Logical Reasoning
English Language
Today In History
Previous Year Question
Syllabus
Know Your State
Know Your Country
Know Your City
Know Your Leader
Books And Authors
Daily Vocabulary
Daily Editorial
Latest Notifications
Exam Dates
Admit Card
Exam Results
Exam Cutoff
Exam Eligibility
Exam Pattern
Answer Key
Important Days

Further Guidance on Distance And Direction Questions

For Asking any query on Distance And Direction Questions please mail Send Email or you can fill the form at KD Live.

About KD Live

KD live has an expertise in providing apt explanations for the Distance And Direction Questions since 2008. More than 10 lakh aspirants have cleared competitive exams under the guidance of Neetu Mam. Study.kdcampus.live is providing free information on various topics and for the Ssc Chsl Exam you can refer the following link Click Here however if you want to practice more questions then please refer the following link Click Here.

Follow us on
Address : 1997, Mukherjee Nagar, 110009
Email : online@kdcampus.org
Call : +91 95551 08888
Download the App
GET IT ON Google Play

About Neetu Mam

Neetu Mam is primarily passionate for the English language and teaching from the last 20 years however for the Distance And Direction Questions. She has guided her team to provide the best explanation for the question.

Follow us on
Address : 1997, Mukherjee Nagar, 110009
Email : online@kdcampus.org
Call : +91 95551 08888
Download the App
GET IT ON Google Play