KD LIVE
STUDY CONTENTS THAT GET YOU SELECTED
5 LAKH+ STUDENTS Already enrolled with our selection focused courses.
30+ EXPERT INSTRUCTORS Our instructors are the best In the industry
10000+ HOURS OF VIDEOS All videos are well-explained for you to get every bit out of the videos
FREE PDF

Distance And Direction Questions Overview

Distance And Direction Questions have a good weightage in the Ssc Chsl Exam and the type of question asked in Ssc Chsl exam is similar to the question mentioned below. It has been solved and explained by KD Live Experts under the guidance of Neetu Mam and they have tried to elaborate the concept used in Distance And Direction Questions.

Comprehension On Distance And Direction Questions

Directions: Study the following information carefully and answer the questions on the basis of the information given below. A and B are two friends. both of them started walking from their houses which are a certain distance apart and return back to their respective houses. A travels 80km north and turns west and travels 30km. Again, he takes a left and travels 60km. after traveling 60km he turn to his left 40km. Similarly, B started traveling 20km north and turns west, and travels 40km. he turns towards his right and travels a distance of 60km and turns 20km right and then takes a south turn and covers a distance of 60km.

Question On Distance And Direction

How far off is A from the point where he started?

Difficulty : Moderate

Average Time : 63 Seconds

Distance And Direction Questions Options

1. 30km
2. 20km
3. 40km
4. 10km
5. None of the above

Distance And Direction Questions Solution

The correct answer is **Option 2** i.e **20km**

Follow us on
Address : 1997, Mukherjee Nagar, 110009
Email : online@kdcampus.org
Call : +91 95551 08888
Download the App
GET IT ON Google Play

KD LIVE
STUDY CONTENTS THAT GET YOU SELECTED
5 LAKH+ STUDENTS Already enrolled with our selection focused courses.
30+ EXPERT INSTRUCTORS Our instructors are the best In the industry
10000+ HOURS OF VIDEOS All videos are well-explained for you to get every bit out of the videos
FREE PDF

Understanding	Application
A is 20km from his starting point. for instance AD is the distance traveled by A that is 80km. and after traveling he reached point C. distance of DC becomes 60km (opposite sides of a parallelogram are equal). AD - DC = 80 -- 60 = 20km Thus he is 20km far from his starting point.	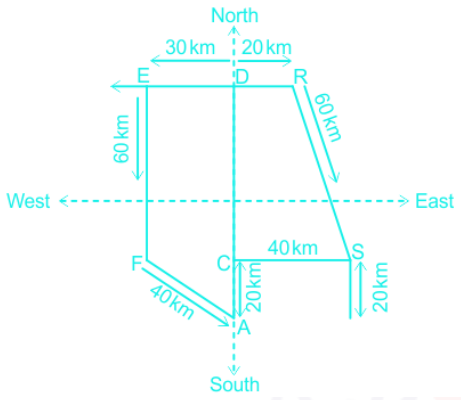

Distance And Direction Questions Tips and Tricks

Follow us on
Address : 1997, Mukherjee Nagar, 110009
Email : online@kdcampus.org
Call : +91 95551 08888
Download the App
GET IT ON Google Play

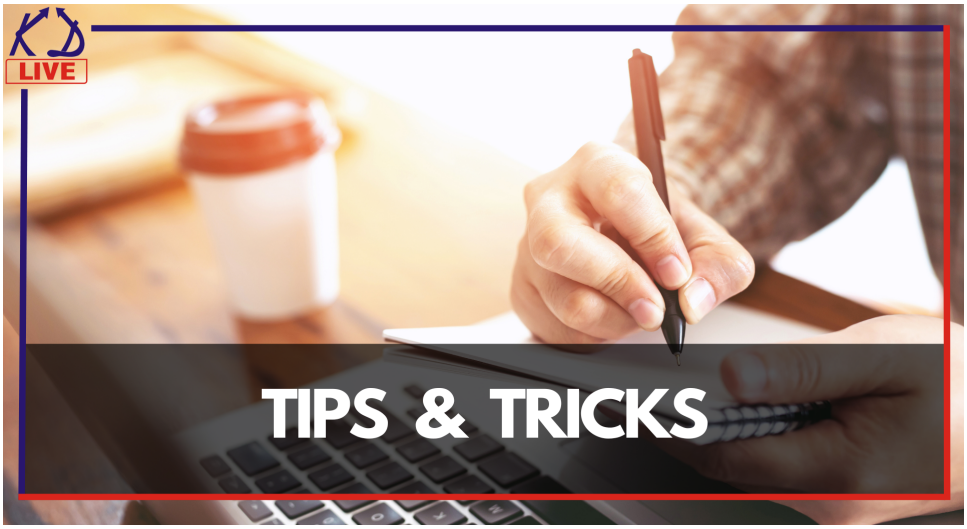

1. Try to solve Distance And Direction Questions without taking any help from the solutions.
2. Distance And Direction Questions require proper usage of concept so firstly read the question thoroughly and then use the right concept.
3. In case you're not able to solve the question in less than 30 seconds in the exam then you should skip the question and move to the next question.

Daily Current Affairs

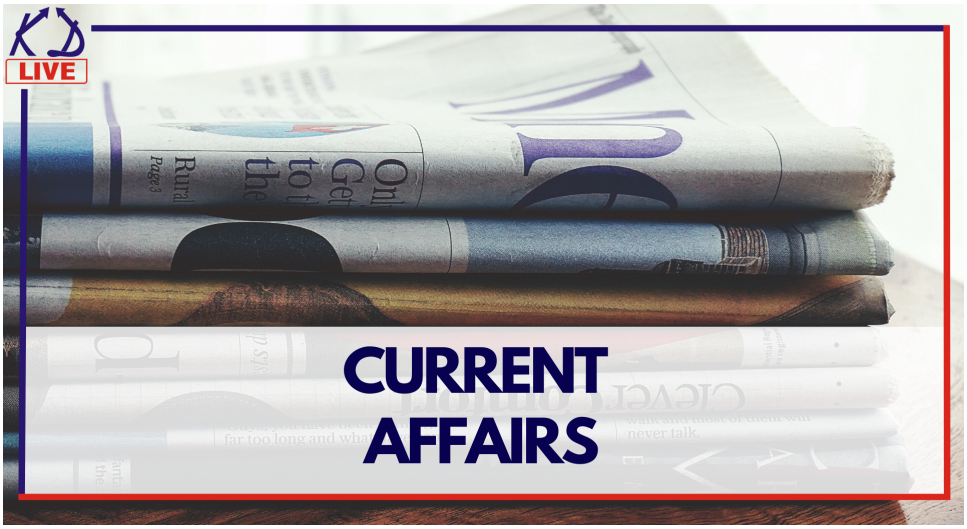

KD Live is providing Current Affairs on a daily basis for SSC and a current affairs quiz too for the practice. For the Current Affairs please Click Here and for the current affairs quiz please Click Here.

KD Live Free Offerings

Follow us on
Address : 1997, Mukherjee Nagar, 110009
Email : online@kdcampus.org
Call : +91 95551 08888
Download the App
GET IT ON Google Play

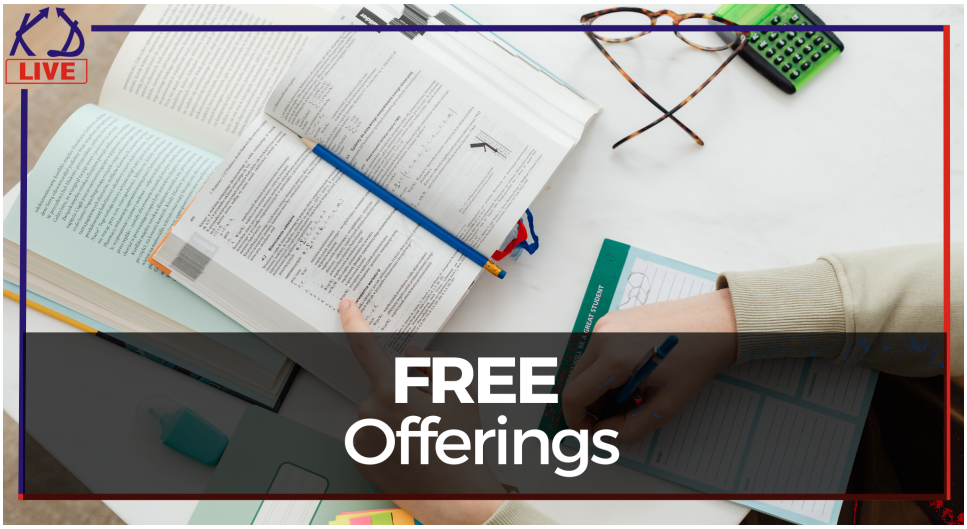

KD Live is Offering Every Information and Study Material required for the self study. Please click on the following links for accessing those.

Study Plan
General Science
General Awareness
General Knowledge
Quantitative Aptitude
Logical Reasoning
English Language
Today In History
Previous Year Question
Syllabus
Know Your State
Know Your Country
Know Your City
Know Your Leader
Books And Authors
Daily Vocabulary
Daily Editorial
Latest Notifications
Exam Dates
Admit Card
Exam Results
Exam Cutoff
Exam Eligibility

Follow us on
Address : 1997, Mukherjee Nagar, 110009
Email : online@kdcampus.org
Call : +91 95551 08888
Download the App
GET IT ON Google Play

KD LIVE
STUDY CONTENTS THAT GET YOU SELECTED
5 LAKH+ STUDENTS Already enrolled with our selection focused courses.
30+ EXPERT INSTRUCTORS Our instructors are the best In the industry
10000+ HOURS OF VIDEOS All videos are well-explained for you to get every bit out of the videos
FREE PDF

Exam Pattern
Answer Key
Important Days

Further Guidance on Distance And Direction Questions

For Asking any query on Distance And Direction Questions please mail Send Email or you can fill the form at KD Live.

About KD Live

KD live has an expertise in providing apt explanations for the Distance And Direction Questions since 2008. More than 10 lakh aspirants have cleared competitive exams under the guidance of Neetu Mam. Study.kdcampus.live is providing free information on various topics and for the Ssc Chsl Exam you can refer the following link Click Here however if you want to practice more questions then please refer the following link Click Here.

About Neetu Mam

Neetu Mam is primarily passionate for the English language and teaching from the last 20 years however for the Distance And Direction Questions. She has guided her team to provide the best explanation for the question.

Follow us on
Address : 1997, Mukherjee Nagar, 110009
Email : online@kdcampus.org
Call : +91 95551 08888
Download the App
GET IT ON Google Play