KD LIVE
STUDY CONTENTS THAT GET YOU SELECTED
5 LAKH+ STUDENTS Already enrolled with our selection focused courses.
30+ EXPERT INSTRUCTORS Our instructors are the best In the industry
10000+ HOURS OF VIDEOS All videos are well-explained for you to get every bit out of the videos
FREE PDF

Distance And Direction Questions Overview

Distance And Direction Questions have a good weightage in the Ssc Chsl Exam and the type of question asked in Ssc Chsl exam is similar to the question mentioned below. It has been solved and explained by KD Live Experts under the guidance of Neetu Mam and they have tried to elaborate the concept used in Distance And Direction Questions.

Comprehension On Distance And Direction Questions

Directions: Study the following information carefully and answer the question given below: ABC is an equilateral triangular ground, point A is northeast of point B and northwest of point C. Distance between A and B is 27m. PQR is another triangular ground that has all sides equal. R is southeast of P and southwest of Q. Distance between PR is 27m. Both triangles ABC and PQR are intersects each other. PQ intersects AB and AC at X and Y respectively. PR intersects AB and BC at W and V respectively. Similarly, QR intersects AC and BC at Z and U respectively. (PX=QY similarly PW=RV) Condition: A@B means A person walks in the northeast direction from point A to B. A#B means A person walks in the southwest direction from point A to B. A%B means A person walks in the east direction from point A to B. A&B means A person walks in the west direction from point A to B. Note: If P@Q%R is given that means A person walks from point P in northeast direction and reaches point Q and then he walks in the east direction from point Q and reaches point R.

Question On Distance And Direction

If the expression “P%Q#U&B” is true about Ram, what is the total distance he travels?

Difficulty : Moderate

Average Time : 90 Seconds

Distance And Direction Questions Options

1. 60m
2. 75m
3. 63m
4. 54m
5. 81m

Follow us on
Address : 1997, Mukherjee Nagar, 110009
Email : online@kdcampus.org
Call : +91 95551 08888
Download the App
GET IT ON Google Play

Distance And Direction Questions Solution

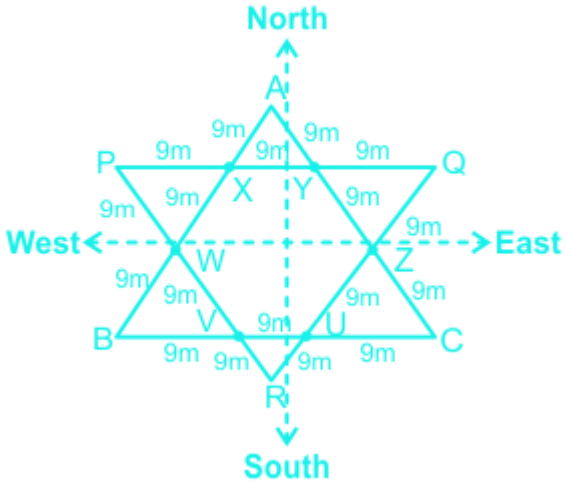

P%Q means Ram walks from point P to point Q in the east direction and the total distance between P and Q is 27m
Q#U means Ram walks from point Q to point U in the southwest direction and the distance between Q and U is 18m
U&B means Ram walks from point U to point B in the west direction and the distance between U and B is 18m.
So, the total distance travelled by Ram is= 27+18+18=63m
Hence the correct answer is **63m.**

Distance And Direction Questions Tips and Tricks

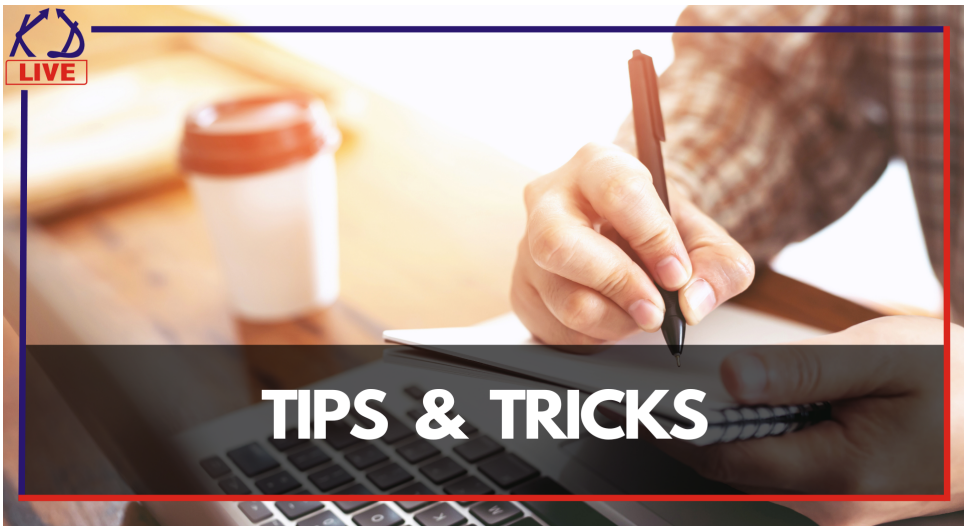

1. Try to solve Distance And Direction Questions without taking any help from the solutions.

Follow us on
Address : 1997, Mukherjee Nagar, 110009
Email : online@kdcampus.org
Call : +91 95551 08888
Download the App
GET IT ON Google Play

Distance And Direction Questions require proper usage of concept so firstly read the question thoroughly and then use the right concept.

3. In case you're not able to solve the question in less than 30 seconds in the exam then you should skip the question and move to the next question.

Daily Current Affairs

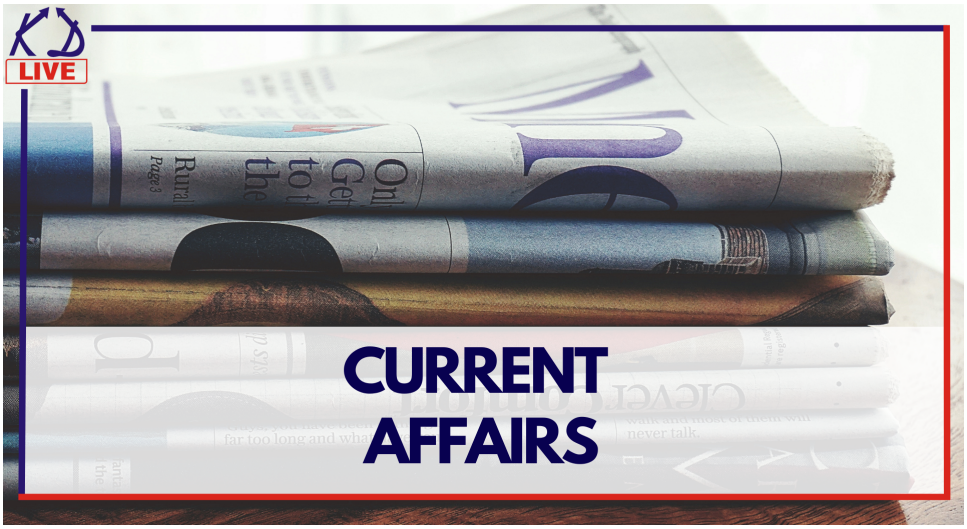

KD Live is providing Current Affairs on a daily basis for SSC and a current affairs quiz too for the practice. For the Current Affairs please Click Here and for the current affairs quiz please Click Here.

KD Live Free Offerings

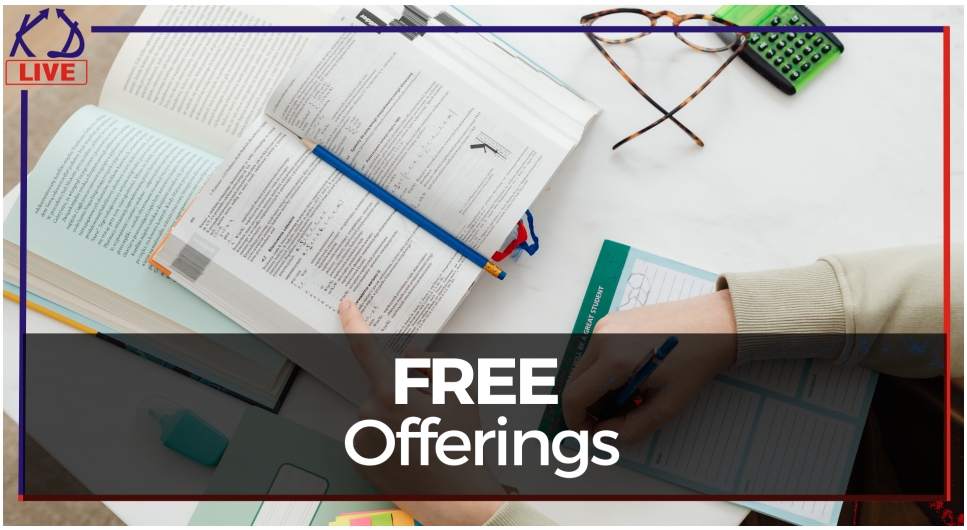

KD Live is Offering Every Information and Study Material required for the self study. Please click on the following links for

Follow us on
Address : 1997, Mukherjee Nagar, 110009
Email : online@kdcampus.org
Call : +91 95551 08888
Download the App
GET IT ON Google Play

accessing those.

Study Plan
General Science
General Awareness
General Knowledge
Quantitative Aptitude
Logical Reasoning
English Language
Today In History
Question Paper
Syllabus
Know Your State
Know Your Country
Know Your City
Know Your Leader
Books And Authors
Daily Vocabulary
Daily Editorial
Latest Notifications
Exam Dates
Admit Card
Exam Results
Exam Cutoff
Exam Eligibility
Exam Pattern
Answer Key
Important Days
Full Form
Previous Year PDF

Further Guidance on Distance And Direction Questions

For Asking any query on Distance And Direction Questions please mail Send Email or you can fill the form at KD Live.

About KD Live

KD live has an expertise in providing apt explanations for the Distance And Direction Questions since 2008. More than 10 lakh aspirants have cleared competitive exams under the guidance of Neetu Mam. Study.kdcampus.live is providing free information on various topics and for the Ssc Chsl Exam you can refer the following link Click Here however if you want to

Follow us on
Address : 1997, Mukherjee Nagar, 110009
Email : online@kdcampus.org
Call : +91 95551 08888
Download the App
GET IT ON Google Play

practice more questions then please refer the following link Click Here.

About Neetu Mam

Neetu Mam is primarily passionate for the English language and teaching from the last 20 years however for the Distance And Direction Questions. She has guided her team to provide the best explanation for the question.

Follow us on
Address : 1997, Mukherjee Nagar, 110009
Email : online@kdcampus.org
Call : +91 95551 08888
Download the App
GET IT ON Google Play